Negative numbers

1 Complete the number lines.

a)

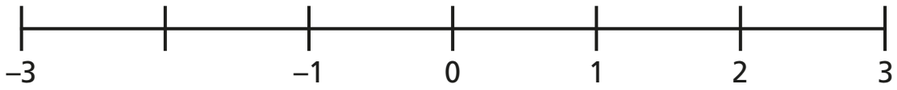

b)

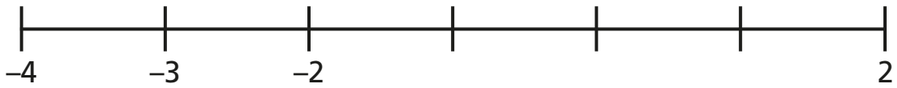

c)

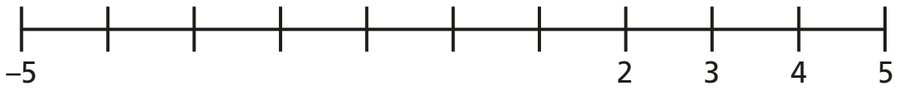

d)

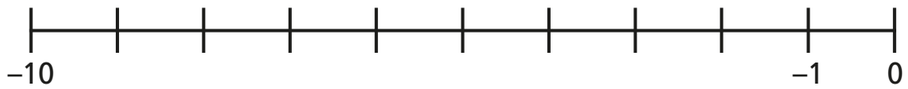

2

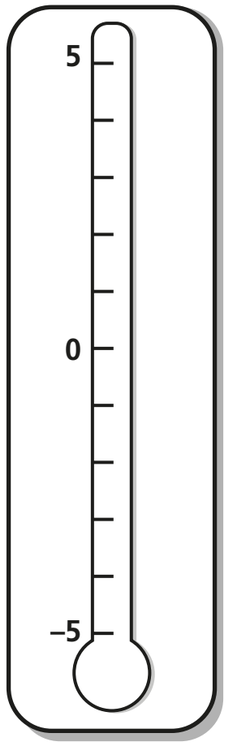

Complete the temperature labels on the thermometer.

Circle the warmest temperature in each pair.

a) 2°C 4°C

b) 5°C 0°C

c) –1°C 1°C

d) –3°C 0°C

e) 4°C –1°C

f) –4°C 1°C

3 **a)** Tommy is counting backwards in 1s starting from 4

Write the first five numbers that Tommy will say.

b) Annie is counting backwards in 2s starting from 4

Write the first five numbers Annie will say.

c) Alex is counting forwards in 3s starting from –4

Write the first five numbers Alex will say.

© White Rose Maths 2019

4

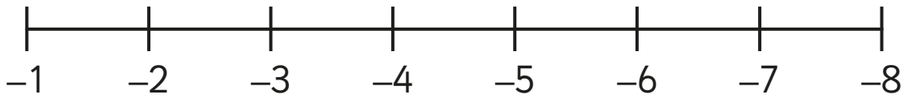

Rosie has labelled a number line.

What mistake has Rosie made?

_____

_____

5 Continue the sequences.

a) 20, 15, 10, ☐, ☐, ☐

b) –10, –8, –6, ☐, ☐, ☐

c) –7, –5, –3, ☐, ☐, ☐

d) 7, 4, 1, ☐, ☐, ☐

e) 75, 50, 25, ☐, ☐, ☐

6 The temperature in London is 5°C.

a) The temperature in Birmingham is 8°C warmer than London.

What is the temperature in Birmingham? ☐

b) The temperature in Manchester is 8°C colder than London.

What is the temperature in Manchester? ☐

7

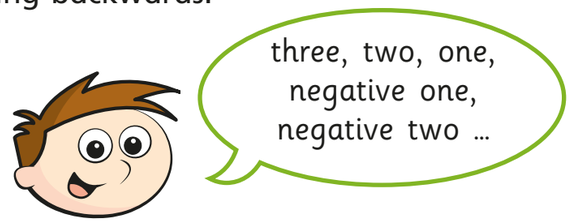

Teddy is counting backwards.

What mistake has Teddy made? Talk about it with a partner.

8

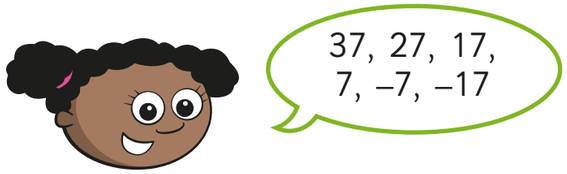

Whitney is counting backwards in 10s from 37

Is Whitney correct? _____

Write the numbers she should say, to check your answer.

_____

_____

© White Rose Maths 2019